1.

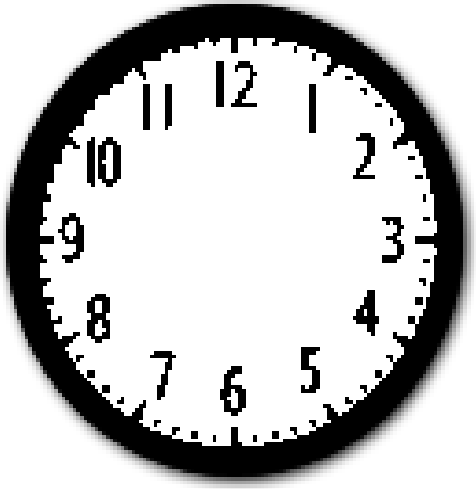

Show **a half past 1** on the clock face below.

2.

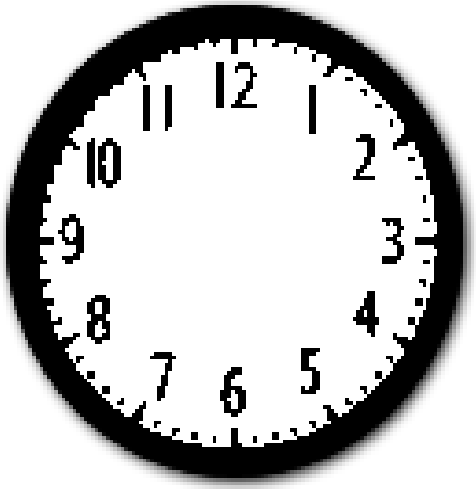

Show **a half past nine** on the clock face below.

3.

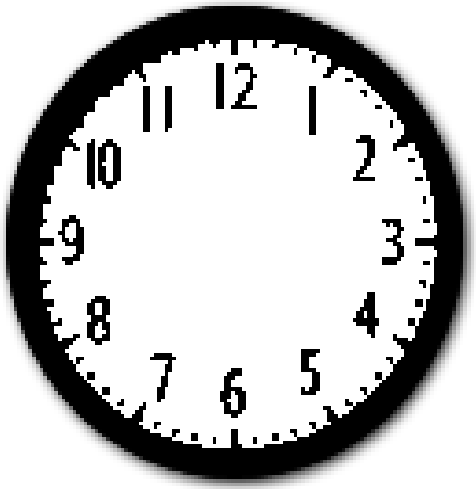

Show **a half past three** on the clock face below.

4.

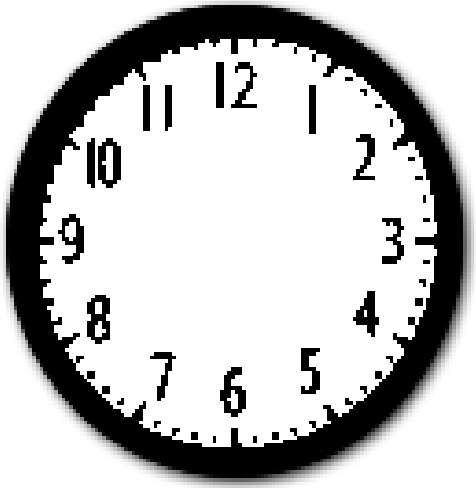

Show **a half past 6** on the clock face below.