1. Name the set symbol below.

$\emptyset$

2.

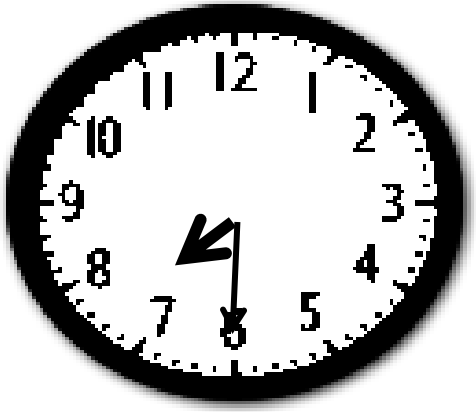

Tell the time shown below.

3.

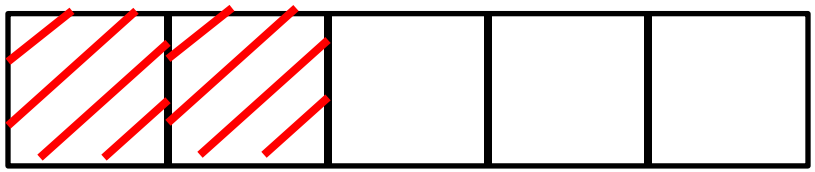

Write the shaded fraction.

4.

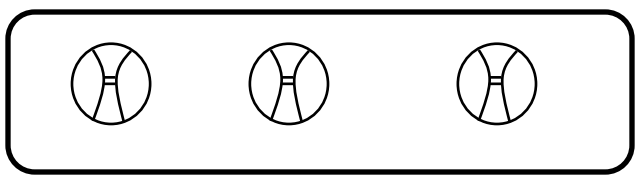

Name the set below.

5. Draw the following shapes.

oval rectangle triangle